Name: _____

First Grade Homework Packet- Winter Break

Due: Monday, Feb. 27th

Please check off when completed:

- ☐ I did ALL of my worksheets
- ☐ I counted by 1s to 100 aloud
- ☐ I counted by 5s and 10s to 100 aloud
- ☐ I practiced my sight words
- ☐ I read my books every day

Email your teacher for any questions!

Have a great vacation!

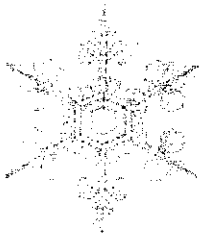

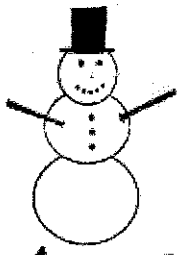

When two vowels go walking, the first one does the talking!

oa Soap Boat

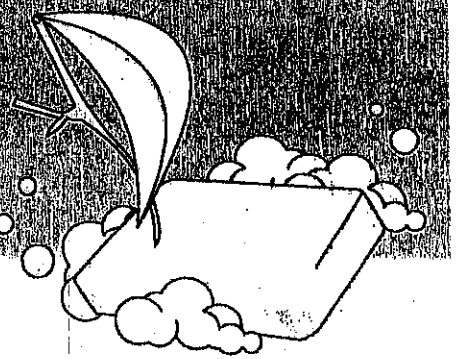

Use **oa** to complete each word to match the picture, then say the word.

1. 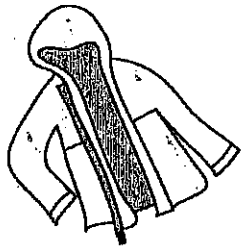

c o a t

2. 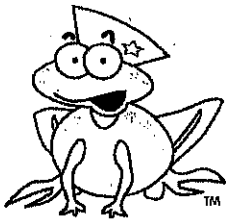

t _ _ d

3. 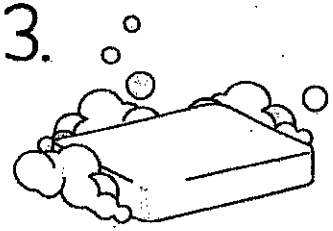

s _ _ p

4. 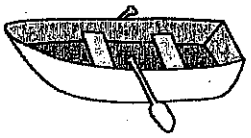

b _ _ t

BRAINWORK! Write the two words from above that rhyme.

_____ and _____

Name _____

long a — mail

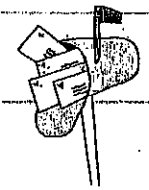

Circle the word that best completes the sentence, then write the word in the blank.

1. The boat has a big _____.

mail
sail
sell

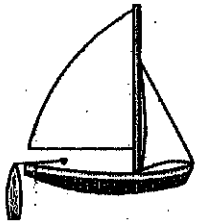

2. We _____ in art class.

pail
pain
paint

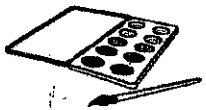

3. The _____ is on the track.

chain
tan
train

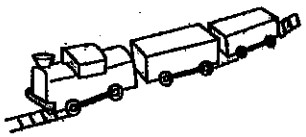

4. The _____ is wet.

rain
run
race

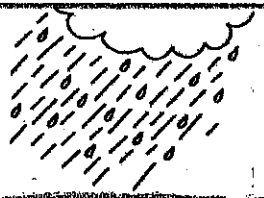

Comments welcome at www.starfall.com/feedback

Name _____

long e — leaf

Use **ea** to complete each word to match the picture, then say the word.

1. 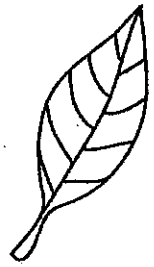
l e a t h

2. 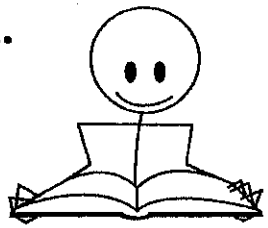
r e a d

3. 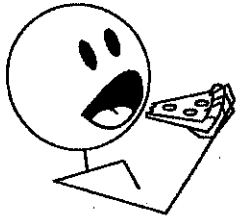
e a t

4. 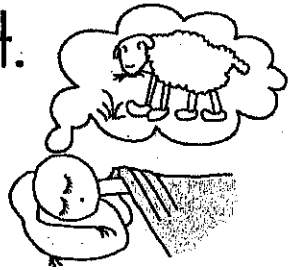
d r e a m

5. 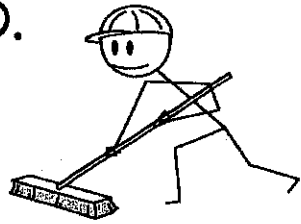
s t e a m

6. 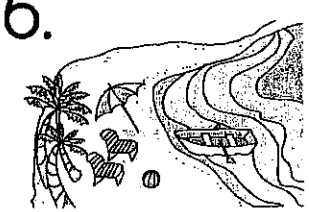
b e a c h

BRAINWORK! Circle the words that are NOT action words.

Name _____

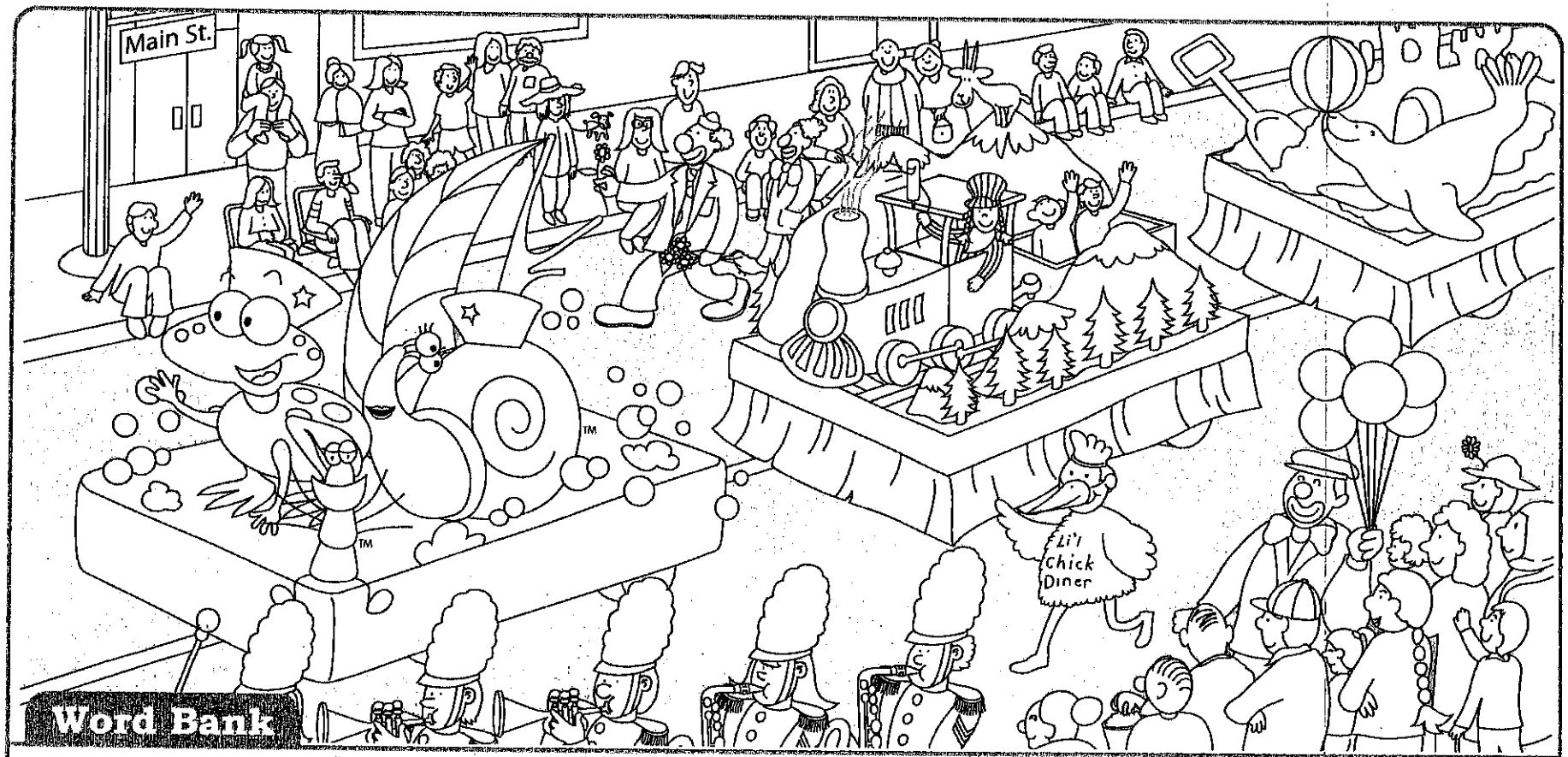

Look at the picture, then circle the things that have long-vowel sounds. Use the Word Bank below to help you.

Word Bank

braid float goat seal snail

soap tail tie toad train

Comments welcome at www.starfall.com/feedback

What time is it?

Name: _____

INSTRUCTIONS: Write the time below each clock.

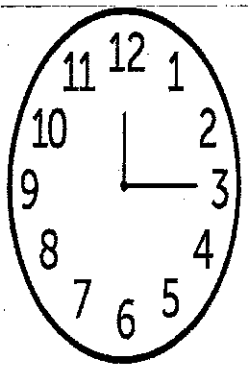

:

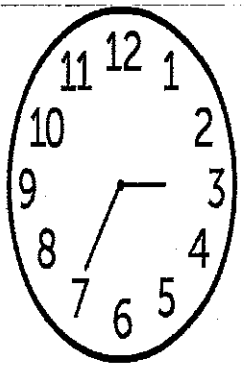

:

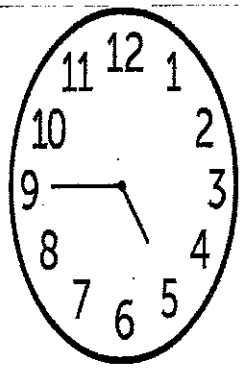

:

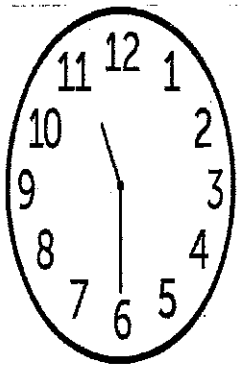

:

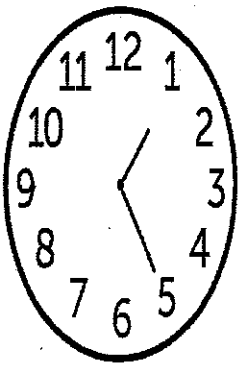

:

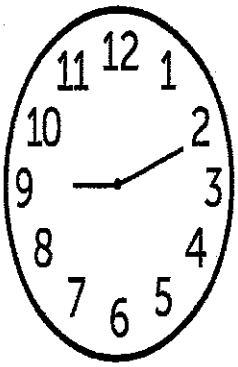

:

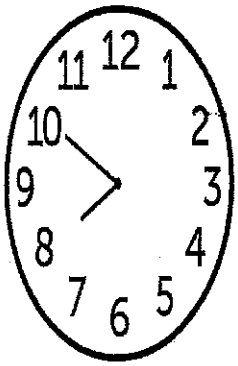

:

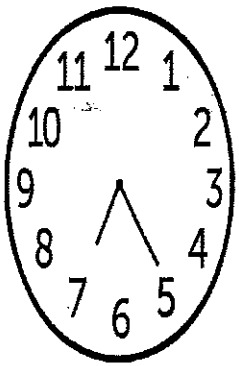

:

PAGING SUPERMOM!
WWW.PAGINGSUPERMOM.COM
© Copyright 2012, free for non-commercial use
All other rights reserved

Match the Time

Draw a line to the clock. Draw a line from the time to the correct time on the clock.

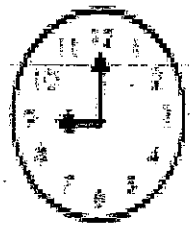

3 o'clock

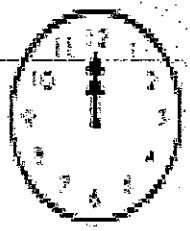

7 o'clock

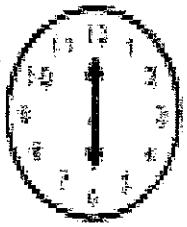

6 o'clock

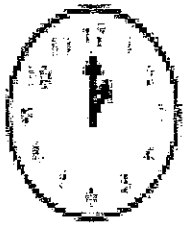

10 o'clock

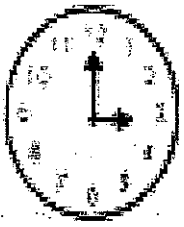

4 o'clock

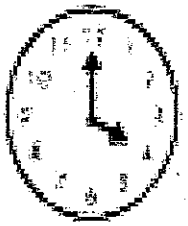

9 o'clock

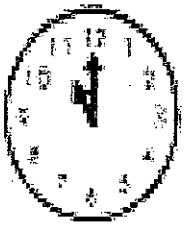

12 o'clock

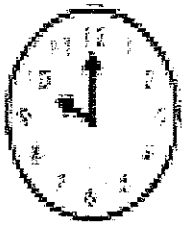

2 o'clock

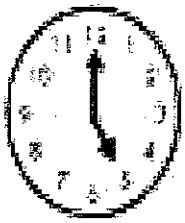

11 o'clock

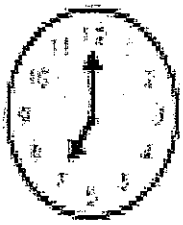

5 o'clock

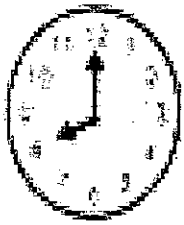

1 o'clock

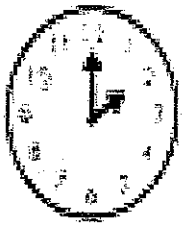

8 o'clock

Name _____

When is it bad to meet a black cat?

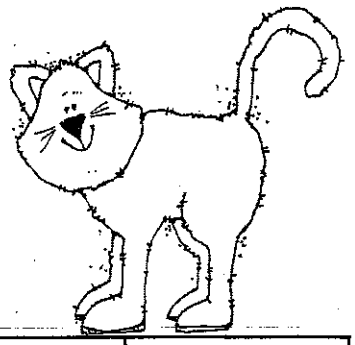

Solve each box. Use the letters to answer the riddle at the bottom of the page.

a 14 -9	e 2 +7	i 14 -6	o 9 -7	u 6 -6	y 12 -8
b 12 -6	c 6 +9	d 8 +4	f 9 +9	g 2 +6	h 10 -3
j 3 +9	k 6 +5	l 9 +7	m 9 +8	n 7 +6	p 1 +9
r 6 +8	s 9 -8	t 10 -4	v 8 +2	w 9 -6	x 4 +7

_____ _____ ' _____ _____ _____ !

3 7 9 13 4 2 0 14 9 5 17 2 0 1 9

Copyright © 2013 Kathy Law

Name: _____

Fill in the blanks

8 + ☐ = 9	1 + ☐ = 6
2 + ☐ = 4	☐ + 1 = 10
☐ + 3 = 8	4 + ☐ = 9
6 + ☐ = 7	☐ + 2 = 3
☐ + 4 = 6	☐ + 6 = 10
3 + ☐ = 5	8 + ☐ = 9
☐ + 9 = 9	☐ + 6 = 9
1 + ☐ = 3	2 + ☐ = 8